HW #5 –EE 380 – 081

Problem # 1

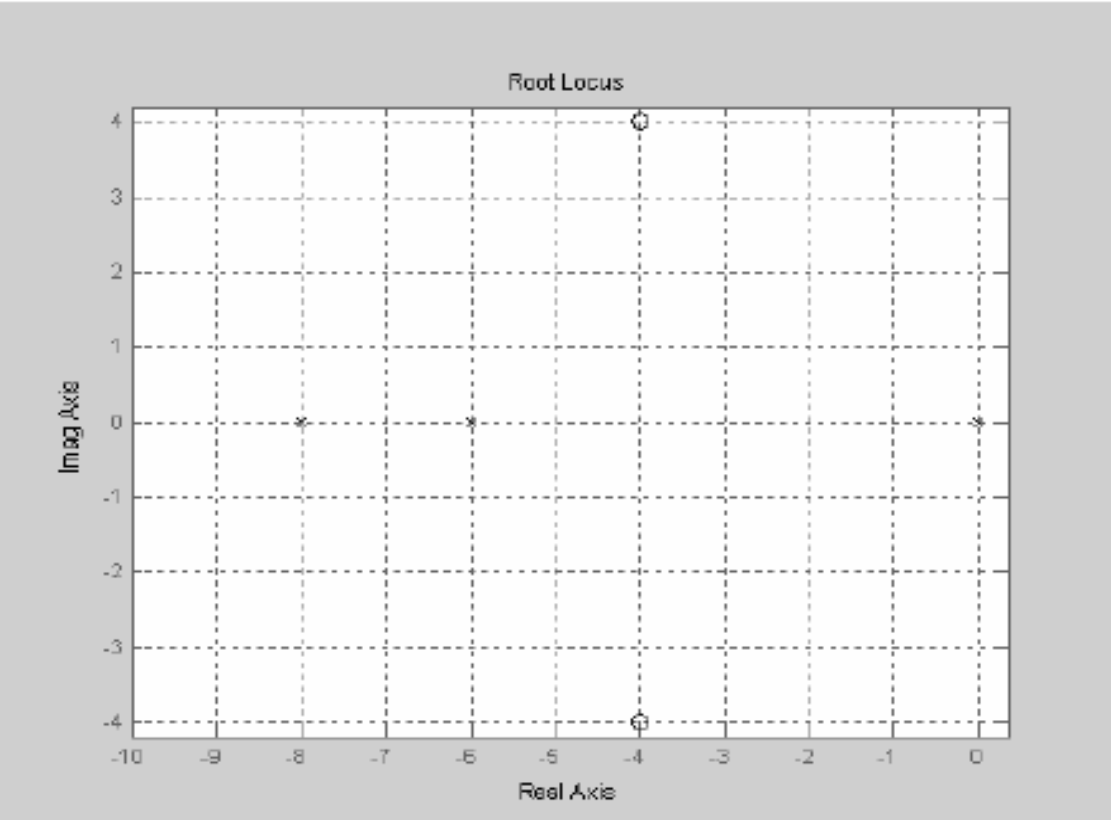

Using the pole-zero plot shown below, do the following for the positive root-locus:

(a) Find the expression for L(s).

(b) How many branches does the root-locus have?

(c) What is the value of K at the poles?

(d) What is the value of K at the zeros?

(e) Sketch and label the real-axis parts of the locus.

(f) Compute, mark and label the asymptote center.

(g) Compute, sketch and label the asymptotes.

(h) Compute the departure angles from the poles.

(i) Compute the arrival angles at the zeros.

(j) How does the arrival angle help you sketch the root-locus?

(k) If the locus crosses the imaginary axis, find ω and K at the crossing point.

(l) Compute K for real values of s in the range where you suspect a break point.

(m) Sketch the general shape of the locus.

Problem #2

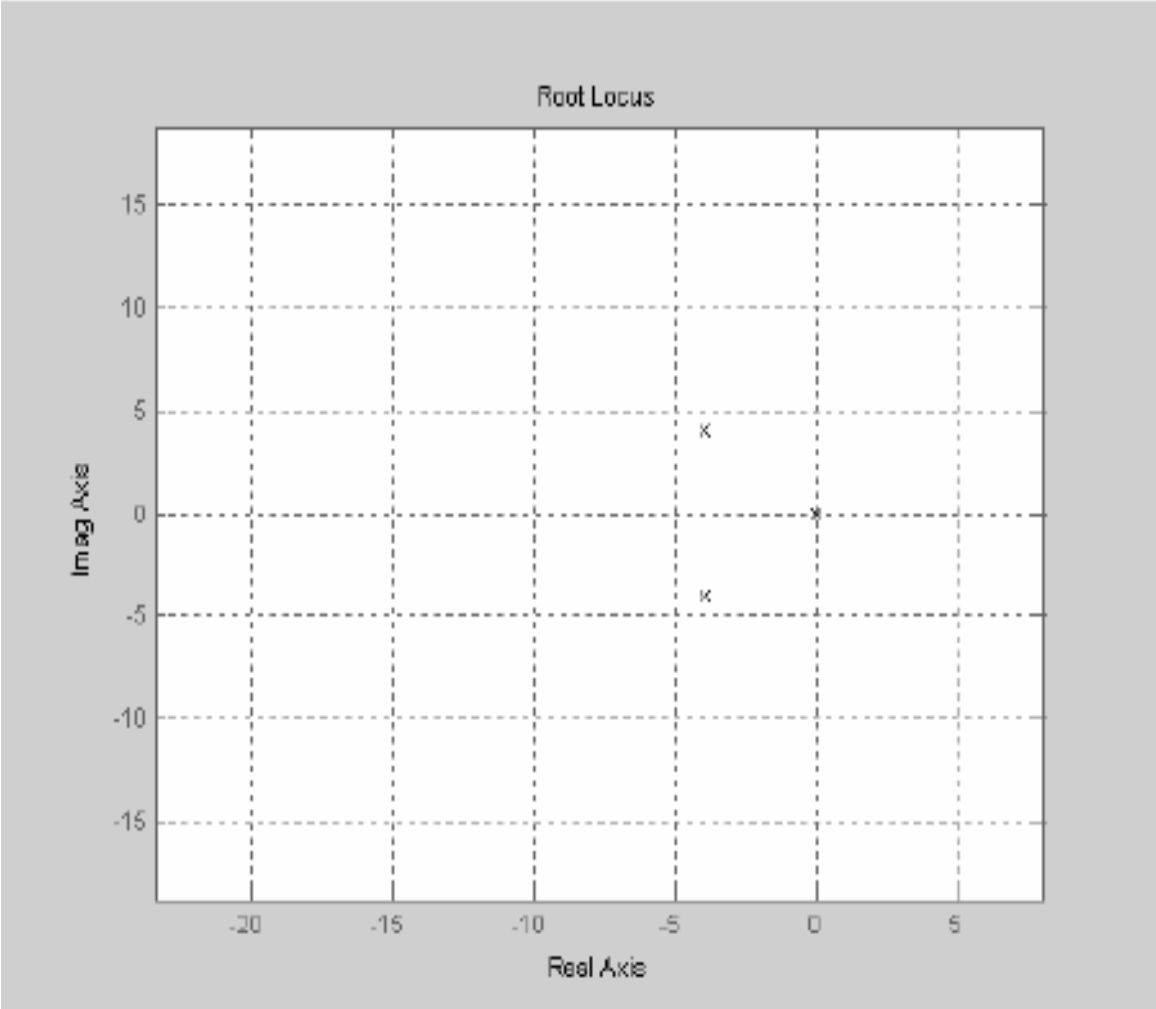

. Using the pole-zero plot shown below, do the following for the positive root-locus:

(a) Find the expression for L(s).

(b) Sketch and label the real-axis parts of the locus.

(c) Compute, mark and label the asymptote center.

(d) Compute, sketch and label the asymptotes.

(e) If the locus crosses the imaginary axis, find ω and K at the crossing point.

(f) Sketch the general shape of the locus.

Problem #3

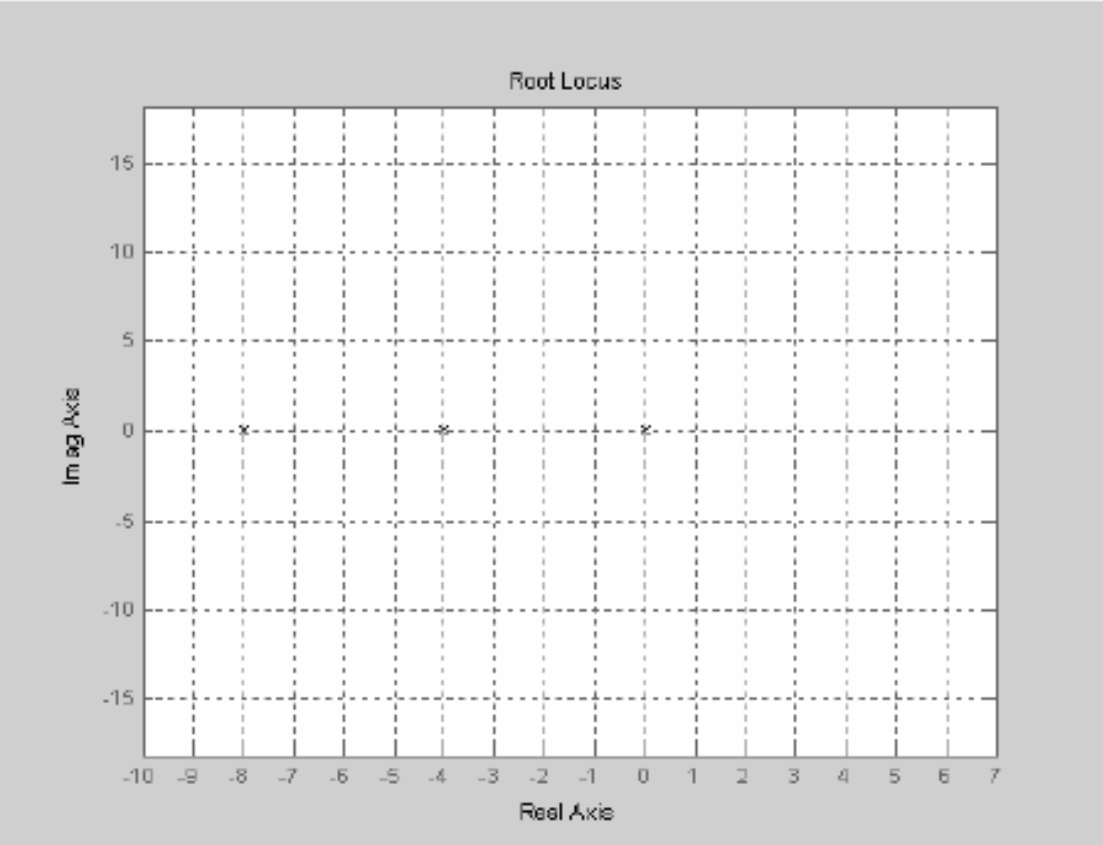

Using the pole-zero plot shown below, do the following for the positive root-locus:

(a) Find the expression for L(s).

(b) Sketch and label the real-axis parts of the locus.

(c) Compute, mark and label the asymptote center.

(d) Compute, sketch and label the asymptotes.

(e) If the locus crosses the imaginary axis, find ω and K at the crossing point.

(f) Plot K for real-values of s. Where is the breakaway point?

(g) Sketch the general shape of the locus.

Problems 4-9 from your text:

E7.1, E7.2, E 7.8, E 7.24, P 7.1, MP 7.4

Note: L(s) = G(s) H(s)