KING FAHD UNIVERSITY OF PETROLEUM & MINERALS

ELECTRICAL ENGINEERING DEPARTMENT

EE 463 – Term 131

HW # 2: Load Flow

Key Solutions

From Text: 6.1; 6.7; 6.12

Extra Problems:

Problem # 1)

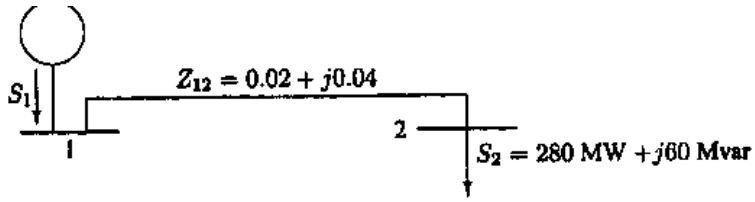

In the power system below, bus 1 is considered as a swing bus with V_1 = 1.0 angle 0°. The line impedance is given in per unit with respect to 100-MVA base.

a) Perform two iterations of Gauss-Siedal method to determine V_2. Assume an initial estimate of $V_2^{(0)} = 1.0 + j0$
b) Assume the voltage at bus 2 converges to $V_2^{(2)} = 0.90 - j0.10$, determine the S_1 and the power loss in the line.

Due Dates:

UTR Classes: Oct. 8th 2013.

MW Classes: Oct. 7th 2013

6.1.

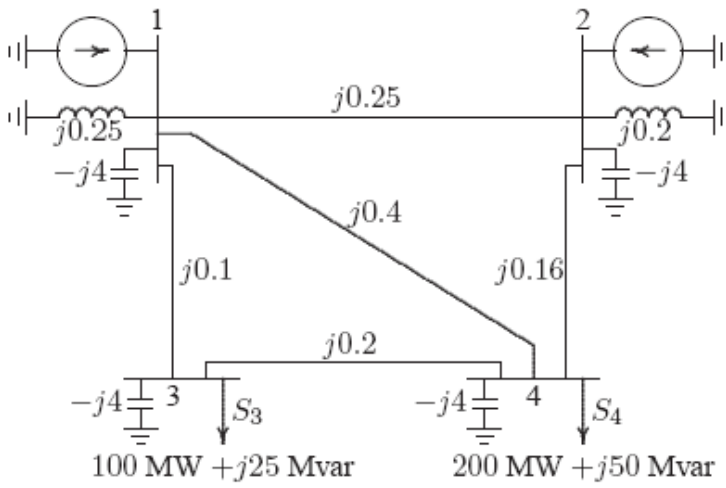

FIGURE 47

A power system network is shown in Figure 47. The generators at buses 1 and 2 are represented by their equivalent current sources with their reactances in per unit on a 100-MVA base. The lines are represented by π model where series reactances and shunt reactances are also expressed in per unit on a 100 MVA base. The loads at buses 3 and 4 are expressed in MW and Mvar.

(a) Assuming a voltage magnitude of 1.0 per unit at buses 3 and 4, convert the loads to per unit impedances. Convert network impedances to admittances and obtain the bus admittance matrix by inspection.

(b) Use the function **Y = ybus(zdata)** to obtain the bus admittance matrix. The function argument **zdata** is a matrix containing the line bus numbers, resistance and reactance. (See Example 6.1.)

One-line diagram for Problem 6.1.

The load impedance in per unit is found from

$$Z = \frac{|V_{L-L}|^2}{S_L^*}\ \Omega \quad \& \quad Z_B = \frac{|V_B|^2}{S_B^*}\ \Omega \quad \text{or} \quad Z = \frac{|V_{pu}|^2}{S_{pu}^*}\ \text{pu}$$

$$Z_3 = \frac{(1.0)^2}{1 - j0.25} = 0.9412 + j0.2353\ \text{pu}$$

$$Z_4 = \frac{(1.0)^2}{2 - j0.5} = 0.4706 + j0.11765\ \text{pu}$$

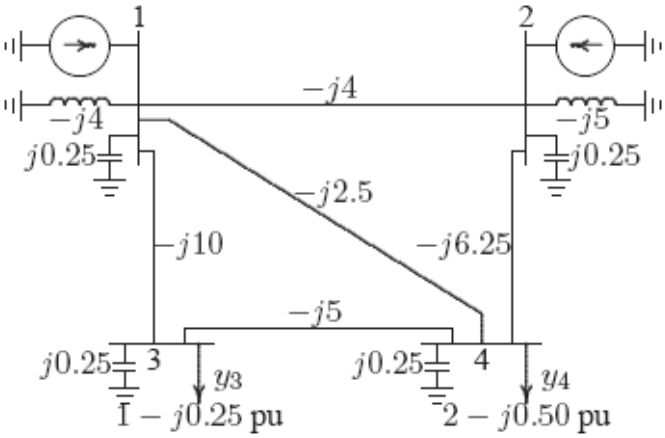

FIGURE 48

Converting all impedances to admittances results in the admittance diagram shown in Figure 48

The admittance diagram for problem 6.1.

The self admittances are

$$Y_{11} = -j4 + j0.25 - j4 - j10 - j2.5 = -j20.25$$
$$Y_{22} = -j5 + j0.25 - j4 - j6.25 = -j15$$
$$Y_{33} = (1 - j0.25) + j0.25 - j10 - j5 = 1 - j15$$
$$Y_{44} = (2 - j0.5) + j0.25 - j2.5 - j6.25 - j5 = 2 - j14$$

Therefore, the bus admittance matrix is

$$Y_{bus} = \begin{bmatrix} -j20.25 & j4 & j10 & j2.5 \\ j4 & -j15 & 0 & j6.25 \\ j10 & 0 & 1 - j15 & j5 \\ j2.5 & j6.25 & j5 & 2 - j14 \end{bmatrix}$$

From the impedance diagram the following data is constructed for use with the function **Y = ybus(Z)**

```
z = [0   1    0       0.25
     0   1    0      -4.0
     0   2    0       0.2
     0   2    0      -4.0
     0   3    0      -4.0
     0   3    0.9412  0.2353
     0   4    0      -4.0
     0   4    0.4706  0.1176
     1   2    0       0.25
     1   3    0       0.10
     1   4    0       0.40
     2   4    0       0.16
     3   4    0       0.20];
   Y=ybus(z)
```

The result is

```
Y =
    0 -20.25i     0 + 4.00i     0 +10.00i     0 + 2.50i
    0 + 4.00i     0 -15.00i     0             0 + 6.25i
    0 +10.00i     0             1 -15.00i     0 + 5.00i
    0 + 2.50i     0 + 6.25i     0 + 5.00i     2 -14.00i
```

6.7.

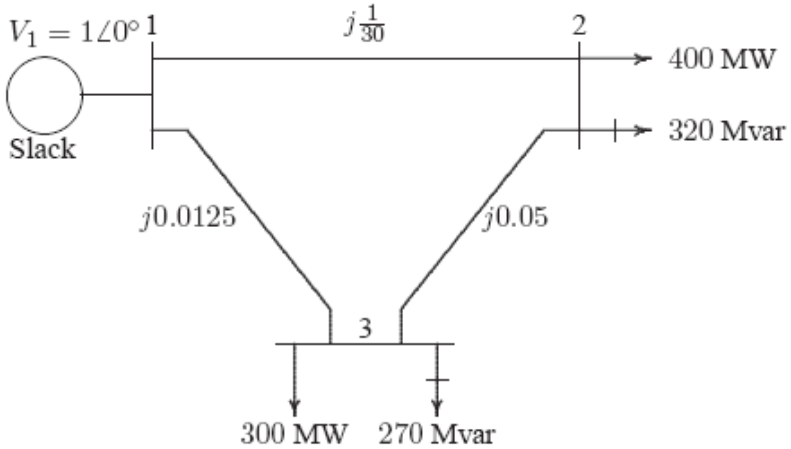

FIGURE 52

Figure 6.6 shows the one-line diagram of a simple three-bus power system with generation at bus 1. The voltage at bus 1 is $V_1 = 1.0\angle 0°$ per unit. The scheduled loads on buses 2 and 3 are marked on the diagram. Line impedances are marked in per unit on a 100 MVA base. For the purpose of hand calculations, line resistances and line charging susceptances are neglected.

(a) Using Gauss-Seidel method and initial estimates of $V_2^{(0)} = 1.0 + j0$ and $V_3^{(0)} = 1.0 + j0$, determine V_2 and V_3. Perform two iterations.

(b) If after several iterations the bus voltages converge to

$$V_2 = 0.90 - j0.10 \text{ pu}$$
$$V_3 = 0.95 - j0.05 \text{ pu}$$

determine the line flows and line losses and the slack bus real and reactive power. Construct a power flow diagram and show the direction of the line flows.

(c) Check the power flow solution using the **lfgauss** and other required programs. (Refer to Example 6.9.) Use a power accuracy of 0.00001 and an acceleration factor of 1.0.

One-line diagram for Problem 6.7.

(a) Line impedances are converted to admittances

$$y_{12} = -j30$$
$$y_{13} = \frac{1}{j0.0125} = -j80$$
$$y_{23} = \frac{1}{j0.05} = -j20$$

At the P-Q buses, the complex loads expressed in per units are

$$S_2^{sch} = -\frac{(400 + j320)}{100} = -4.0 - j3.2 \text{ pu}$$
$$S_3^{sch} = -\frac{(300 + j270)}{100} = -3.0 - j2.7 \text{ pu}$$

For hand calculation, we use (6.28). Bus 1 is taken as reference bus (slack bus). Starting from an initial estimate of $V_2^{(0)} = 1.0 + j0.0$ and $V_3^{(0)} = 1.0 + j0.0$, V_2 and V_3 are computed from (6.28) as follows

$$\begin{aligned} V_2^{(1)} &= \frac{\frac{S_2^{sch*}}{V_2^{(0)*}} + y_{12}V_1 + y_{23}V_3^{(0)}}{y_{12} + y_{23}} \\ &= \frac{\frac{-4.0+j3.2}{1.0-j0} + (-j30)(1.0 + j0) + (-j20)(1.0 + j0)}{-j50} \\ &= 0.936 - j0.08 \end{aligned}$$

and

$$\begin{aligned} V_3^{(1)} &= \frac{\frac{S_3^{sch*}}{V_3^{(0)*}} + y_{13}V_1 + y_{23}V_2^{(1)}}{y_{13} + y_{23}} \\ &= \frac{\frac{-3.0+j2.7}{1-j0} + (-j80)(1.0 + j0) + (-j20)(0.936 - j0.08)}{-j100} \\ &= 0.9602 - j0.046 \end{aligned}$$

For the second iteration we have

$$\begin{aligned} V_2^{(2)} &= \frac{\frac{-4.0+j3.2}{0.936+j0.08} + (-j30)(1.0 + j0) + (-j20)(0.9602 - j0.046)}{-j50} \\ &= 0.9089 - j0.0974 \end{aligned}$$

and

$$\begin{aligned} V_3^{(2)} &= \frac{\frac{-3.0+j2.7}{0.9602+j0.046} + (-j80)(1.0 + j0) + (-j20)(0.9089 - j0.0974)}{(-j100)} \\ &= 0.9522 - j0.0493 \end{aligned}$$

The process is continued and a solution is converged with an accuracy of 5×10^{-5} per unit in seven iterations as given below.

$$
\begin{aligned}
V_2^{(3)} &= 0.9020 - j0.0993 & V_3^{(3)} &= 0.9505 - j0.0498 \\
V_2^{(4)} &= 0.9004 - j0.0998 & V_3^{(4)} &= 0.9501 - j0.0500 \\
V_2^{(5)} &= 0.9001 - j0.1000 & V_3^{(5)} &= 0.9500 - j0.0500 \\
V_2^{(6)} &= 0.9000 - j0.1000 & V_3^{(6)} &= 0.9500 - j0.0500 \\
V_2^{(7)} &= 0.9000 - j0.1000 & V_3^{(7)} &= 0.9500 - j0.0500
\end{aligned}
$$

The final solution is

$$
\begin{aligned}
V_2 &= 0.90 - j0.10 = 0.905554\angle{-6.34^\circ} \quad \text{pu} \\
V_3 &= 0.95 - j0.05 = 0.9513\angle{-3.0128^\circ} \quad \text{pu}
\end{aligned}
$$

(b) With the knowledge of all bus voltages, the slack bus power is obtained from (6.27)

$$
\begin{aligned}
P_1 - jQ_1 &= V_1^*[V_1(y_{12} + y_{13}) - (y_{12}V_2 + y_{13}V_3)] \\
&= 1.0[1.0(-j30 - j80) - (-j30)(0.9 - j0.1) - \\
&\quad (-j80)(0.95 - j0.05)] \\
&= 7.0 - j7.0
\end{aligned}
$$

or the slack bus real and reactive powers are $P_1 = 7.0$ pu = 700 MW and $Q_1 = 7.0$ pu $= 700$ Mvar.

To find the line flows, first the line currents are computed. With line charging capacitors neglected, the line currents are

$$
\begin{aligned}
I_{12} &= y_{12}(V_1 - V_2) = (-j30)[(1.0 + j0) - (0.90 - j0.10)] = 3.0 - j3.0 \\
I_{21} &= -I_{12} = -3.0 + j3.0 \\
I_{13} &= y_{13}(V_1 - V_3) = (-j80)[(1.0 + j0) - (0.95 - j.05)] = 4.0 - j4.0 \\
I_{31} &= -I_{13} = -4.0 + j4.0 \\
I_{23} &= y_{23}(V_2 - V_3) = (-j20)[(0.90 - j0.10) - (0.95 - j.05)] = -1.0 + j1.0 \\
I_{32} &= -I_{23} = 1.0 - j1.0
\end{aligned}
$$

The line flows are

$$
\begin{aligned}
S_{12} = V_1 I_{12}^* &= (1.0 + j0.0)(3.0 + j3) = 3.0 + j3.0 \ \text{ pu} \\
&= 300 \ \text{ MW} + j300 \ \text{ Mvar}
\end{aligned}
$$

$$
\begin{aligned}
S_{21} = V_2 I_{21}^* &= (0.90 - j0.10)(-3 - j3) = -3.0 - j2.4 \ \text{ pu} \\
&= -300 \ \text{ MW} - j240 \ \text{ Mvar} \\
S_{13} = V_1 I_{13}^* &= (1.0 + j0.0)(4.0 + j4.0) = 4.0 + j4.0 \ \text{ pu} \\
&= 400 \ \text{ MW} + j400 \ \text{ Mvar} \\
S_{31} = V_3 I_{31}^* &= (0.95 - j0.05)(-4.0 - j4.0) = -4.0 - j3.6 \ \text{ pu} \\
&= -400 \ \text{ MW} - j360 \ \text{ Mvar} \\
S_{23} = V_2 I_{23}^* &= (0.90 - j0.10)(-1.0 - j1.0) = -1.0 - j0.80 \ \text{ pu} \\
&= -100 \ \text{ MW} - j80 \ \text{ Mvar} \\
S_{32} = V_3 I_{32}^* &= (0.95 - j0.05)(1 + j1) = 1.0 + j0.9 \ \text{ pu} \\
&= 100 \ \text{ MW} + j90 \ \text{ Mvar}
\end{aligned}
$$

and the line losses are

$$
\begin{aligned}
S_{L\ 12} &= S_{12} + S_{21} = 0.0 \ \text{ MW} + j60 \ \text{ Mvar} \\
S_{L\ 13} &= S_{13} + S_{31} = 0.0 \ \text{ MW} + j40 \ \text{ Mvar} \\
S_{L\ 23} &= S_{23} + S_{32} = 0.0 \ \text{ MW} + j10 \ \text{ Mvar}
\end{aligned}
$$

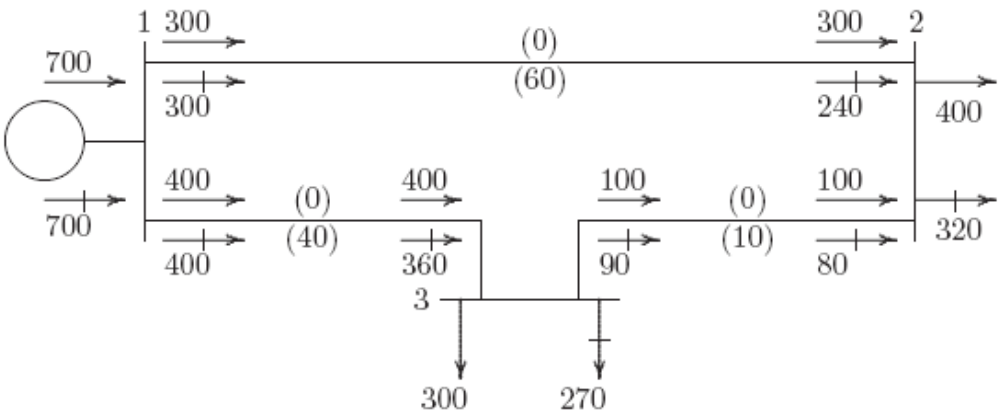

FIGURE 53

The power flow diagram is shown in Figure 6.7, where real power direction is indicated by $\rightarrow$ and the reactive power direction is indicated by $\mapsto$. The values within parentheses are the real and reactive losses in the line.

Power flow diagram of Problem 6.7 (powers in MW and Mvar).

(c) The power flow program **lfgauss** is used to obtain the solution, with the following statements:

```
clear
basemva = 100;  accuracy = 0.000001; accel = 1.1; maxiter = 100;
```

```
%      Problem   6.7(c)
%      Bus  Bus Voltage Angle -Load---   -Generator-- Injected
%       No code Mag. Degree MW  MVAR  MW  MVAR Qmin Qmax  Mvar
busdata=[1   1  1.0   0.0  0.0  0.0   0.0  0.0   0   0    0
         2   0  1.0   0.0  400  320   0.0  0.0   0   0    0
         3   0  1.0   0.0  300  270   0.0  0.0   0   0    0];

%                                    Line code
%        Bus bus   R    X   1/2 B    = 1 for lines
%         nl  nr pu    pu     pu     >1 or <1 tr. tap at bus nl
linedata=[1   2  0.0  1/30    0.0        1
          1   3  0.0  0.0125  0.0        1
          2   3  0.0  0.050   0.0        1];
disp('Problem 6.7(c)')
lfybus                          % form the bus admittance matrix
lfgauss            % Load flow solution by Gauss-Seidel method
busout          % Prints the power flow solution on the screen
lineflow      % Computes and displays the line flow and losses
```

The above statements are saved in the file **ch6p7c.m**. Run the program to obtain the solution.

6.12.

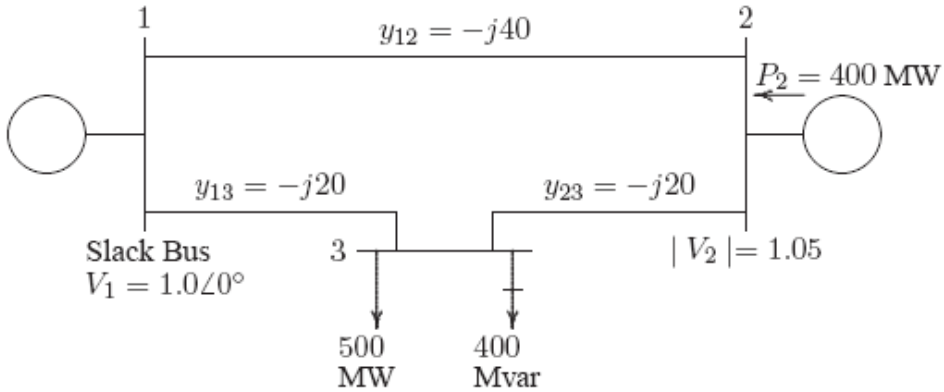

FIGURE 60

Figure 60 shows the one-line diagram of a simple three-bus power system with generation at buses 1 and 2. The voltage at bus 1 is $V = 1.0\angle 0^\circ$ per unit. Voltage magnitude at bus 2 is fixed at 1.05 pu with a real power generation of 400 MW. A load consisting of 500 MW and 400 Mvar is taken from bus 3. Line admittances are marked in per unit on a 100 MVA base. For the purpose of hand calculations, line resistances and line charging susceptances are neglected.

One-line diagram for problem 6.12.

(a) Show that the expression for the real power at bus 2 and real and reactive power at bus 3 are

$$P_2 = 40|V_2||V_1|\cos(90^\circ - \delta_2 + \delta_1) + 20|V_2||V_3|\cos(90^\circ - \delta_2 + \delta_3)$$
$$P_3 = 20|V_3||V_1|\cos(90^\circ - \delta_3 + \delta_1) + 20|V_3||V_2|\cos(90^\circ - \delta_3 + \delta_2)$$
$$Q_3 = -20|V_3||V_1|\sin(90^\circ - \delta_3 + \delta_1) - 20|V_3||V_2|\sin(90^\circ - \delta_3 + \delta_2) + 40|V_3|^2$$

(b) Using Newton-Raphson method, start with the initial estimates of ${V_2}^{(0)} = 1.05 + j0$ and ${V_3}^{(0)} = 1.0 + j0$, and keeping $|V_2| = 1.05$ pu, determine the phasor values of V_2 and V_3. Perform two iterations.

(c) Check the power flow solution for Problem 6.12 using the **lfnewton** and other required programs. Assume the regulated bus (bus # 2) reactive power limits are between 0 and 600 Mvar.

By inspection, the bus admittance matrix in polar form is

$$Y_{bus} = \begin{bmatrix} 60\angle -\frac{\pi}{2} & 40\angle \frac{\pi}{2} & 20\angle \frac{\pi}{2} \\ 40\angle \frac{\pi}{2} & 60\angle -\frac{\pi}{2} & 20\angle \frac{\pi}{2} \\ 20\angle \frac{\pi}{2} & 20\angle \frac{\pi}{2} & 40\angle -\frac{\pi}{2} \end{bmatrix}$$

(a) The power flow equation with voltages and admittances expressed in polar form is

$$P_i = \sum_{j=1}^{n} |V_i||V_j||Y_{ij}| \cos(\theta_{ij} - \delta_i + \delta_j)$$

$$Q_i = -\sum_{j=1}^{n} |V_i||V_j||Y_{ij}| \sin(\theta_{ij} - \delta_i + \delta_j)$$

Substituting the elements of the bus admittance matrix in the above equations for P_2, P_3, and Q_3 will result in the given equations.

(b) Elements of the Jacobian matrix are obtained by taking partial derivatives of the given equations with respect to δ_2, δ_3 and $|V_3|$.

$$\frac{\partial P_2}{\partial \delta_2} = 40|V_2||V_1| \sin(\frac{\pi}{2} - \delta_2 + \delta_1) + 20|V_2||V_3| \sin(\frac{\pi}{2} - \delta_2 + \delta_3)$$

$$\frac{\partial P_2}{\partial \delta_3} = -20|V_2||V_3| \sin(\frac{\pi}{2} - \delta_2 + \delta_3)$$

$$\frac{\partial P_2}{\partial |V_3|} = 20|V_2| \cos(\frac{\pi}{2} - \delta_2 + \delta_3)$$

$$\frac{\partial P_3}{\partial \delta_2} = -20|V_3||V_2| \sin(\frac{\pi}{2} - \delta_3 + \delta_2)$$

$$\frac{\partial P_3}{\partial \delta_3} = 20|V_3||V_1| \sin(\frac{\pi}{2} - \delta_3 + \delta_1) + 20|V_3||V_2| \sin(\frac{\pi}{2} - \delta_3 + \delta_2)$$

$$\frac{\partial P_3}{\partial |V_3|} = 20|V_1| \cos(\frac{\pi}{2} - \delta_3 + \delta_1) + 20|V_2| \cos(\frac{\pi}{2} - \delta_3 + \delta_2)$$

$$\frac{\partial Q_3}{\partial \delta_2} = -20|V_3||V_2| \cos(\frac{\pi}{2} - \delta_3 + \delta_2)$$

$$\frac{\partial Q_3}{\partial \delta_3} = 20|V_3||V_1| \cos(\frac{\pi}{2} - \delta_3 + \delta_1) + 20|V_3||V_2| \cos(\frac{\pi}{2} - \delta_3 + \delta_2)$$

$$\frac{\partial Q_3}{\partial |V_3|} = -20|V_1| \sin(\frac{\pi}{2} - \delta_3 + \delta_1) - 20|V_2| \sin(\frac{\pi}{2} - \delta_3 + \delta_2) + 80|V_3|$$

The load and generation expressed in per units are

$$P_2^{sch} = \frac{400}{100} = 4.0 \text{ pu}$$

$$S_3^{sch} = -\frac{(500 + j400)}{100} = -5.0 - j4.0 \text{ pu}$$

The slack bus voltage is $V_1 = 1.0\angle 0$ pu, and the bus 2 voltage magnitude is $|V_2| = 1.05$ pu. Starting with an initial estimate of $|V_3^{(0)}| = 1.0$, $\delta_2^{(0)} = 0.0$, and $\delta_3^{(0)} = 0.0$, the power residuals are

$$\begin{aligned}
\Delta P_2^{(0)} &= P_2^{sch} - P_2^{(0)} = 4.0 - (0) = 4.0 \\
\Delta P_3^{(0)} &= P_3^{sch} - P_3^{(0)} = -5.0 - (0) = -5.0 \\
\Delta Q_3^{(0)} &= Q_3^{sch} - Q_3^{(0)} = -4.0 - (-1.0) = -3.0
\end{aligned}$$

Evaluating the elements of the Jacobian matrix with the initial estimate, the set of linear equations in the first iteration becomes

$$\begin{bmatrix} -2.8600 \\ 1.4384 \\ -0.2200 \end{bmatrix} = \begin{bmatrix} 63 & -21 & 0 \\ -21 & 41 & 0 \\ 0 & 0 & 39 \end{bmatrix} \begin{bmatrix} \Delta\delta_2^{(0)} \\ \Delta\delta_3^{(0)} \\ \Delta|V_3^{(0)}| \end{bmatrix}$$

Obtaining the solution of the above matrix equation, the new bus voltages in the first iteration are

$$\begin{aligned}
\Delta\delta_2^{(0)} &= 0.0275 \qquad \delta_2^{(1)} = 0 + 0.0275 = 0.0275 \text{ radian} = 1.5782^\circ \\
\Delta\delta_3^{(0)} &= -0.1078 \qquad \delta_3^{(1)} = 0 + (-0.1078) = -0.1078 \text{ radian} = -6.1790^\circ \\
\Delta|V_3^{(0)}| &= -0.0769 \qquad |V_3^{(1)}| = 1 + (-0.0769) = 0.9231 \text{ pu}
\end{aligned}$$

For the second iteration, we have

$$\begin{bmatrix} 0.2269 \\ -0.3965 \\ -0.5213 \end{bmatrix} = \begin{bmatrix} 61.1913 & -19.2072 & 2.8345 \\ -19.2072 & 37.5615 & -4.9871 \\ 2.6164 & -4.6035 & 33.1545 \end{bmatrix} \begin{bmatrix} \Delta\delta_2^{(1)} \\ \Delta\delta_3^{(1)} \\ \Delta|V_3^{(1)}| \end{bmatrix}$$

and

$$\begin{aligned}
\Delta\delta_2^{(1)} &= 0.0006 \qquad \delta_2^{(2)} = 0.0275 + 0.0006 = 0.0281 \text{ radian} = 1.61^\circ \\
\Delta\delta_3^{(1)} &= -0.0126 \qquad \delta_3^{(2)} = -0.1078 + (-0.0126) = -0.1204 \text{ radian} = -6.898^\circ \\
\Delta|V_3^{(1)}| &= -0.0175 \qquad |V_3^{(2)}| = 0.9231 + (-0.0175) = 0.9056 \text{ pu}
\end{aligned}$$

(c) The power flow program **lfnewton** is used to obtain the solution, with the following statements:

```
clear
basemva = 100;  accuracy = 0.000001;  maxiter = 10;

%      Problem   6.12(c)
%      Bus  Bus Voltage Angle -Load---   -Generator-- Injected
%       No code Mag. Degree MW  MVAR  MW  MVAR Qmin Qmax  Mvar
busdata=[1   1  1.0   0.0  0.0  0.0   0.0  0.0   0   0    0
         2   2  1.05  0.0    0    0   400  0.0  600  0    0
         3   0  1.0   0.0  500  400   0.0  0.0   0   0    0];

%                                   Line code
%        Bus bus  R    X    1/2 B   = 1 for lines
%         nl  nr pu   pu      pu    >1 or <1 tr. tap at bus nl
linedata=[1   2  0.0  0.025   0.0        1
          1   3  0.0  0.05    0.0        1
          2   3  0.0  0.05    0.0        1];
disp('Problem 6.12(c)')
lfybus                          % form the bus admittance matrix
lfnewton          % Power flow solution by Gauss-Seidel method
busout          % Prints the power flow solution on the screen
lineflow      % Computes and displays the line flow and losses
```

The above statements are saved in the file **ch6p12c.m**. Run the program to obtain the solution.

Problem # 1)

a) $Z_{12} = 0.02 + j\,0.04$

$y_{12} = \frac{1}{0.02 + j\,0.04} = \frac{0.02 - j\,0.04}{(0.02)^2 + (0.04)^2} = \frac{0.02 - j\,0.04}{2 \times 10^{-3}} = \underline{10 - j\,20}$

$= 22.36\angle$

$S_2^{sched} = (P_G - P_L) + j(Q_G - Q_L) = \underline{-2.8 - j\,0.6}$ pu

$V_2^{(0)} = 1.0 + j\,0$; $V_1 = 1.0\angle 0$

$V_2^{(1)} = \frac{\frac{-2.8 + j\,0.6}{(1 - j\,0)} + (10 - j\,20)(1.0 + j\,0)}{10 - j\,20} = 0.92 - j\,0.1$

$V_2^{(2)} = \frac{\left(\frac{-2.8 + j\,0.6}{0.92 + 0.1}\right) + (10 - j\,20)(1 + j\,0)}{10 - j\,20} = \underline{0.9024 - j\,0.098}$

(b) $V_1 = \underline{1 + j\,0}$; $V_2 = \underline{0.9 - j\,0.1}$

$i_{12} = y_{12}(V_1 - V_2) = \underline{3.0 - j\,1.0}$ = I_{21}

$S_{12} = S_1 = V_1 I_1^* = 3.0 + j\,1.0 = \underline{300 + j\,100}$ MVA

Losses (real) = 20 MW

Loss (react) = $\underline{40}$ MVAr